THE KENYA NATIONAL EXAMINATIONS COUNCIL
Kenya Certificate of Secondary Education

443/2

— AGRICULTURE — Paper 2

(THEORY)

Apr. 2021 – 2 hours

Name ..... Index Number .....

Candidate's Signature ..... Date .....

Instructions to candidates

(a) *Write your name and index number in the spaces provided above.*
(b) *Sign and write the date of examination in the spaces provided above.*
(c) *This paper consists of **three** sections; **A**, **B** and **C**.*
(d) *Answer **all** the questions in sections **A** and **B**.*
(e) *Answer any **two** questions in section **C**.*
(f) *All answers should be written in the spaces provided.*
(g) ***This paper consists of 16 printed pages.***
(h) ***Candidates should check the question paper to ascertain that all the pages are printed as indicated and that no questions are missing.***
(i) ***Candidates should answer the questions in English.***

For Examiner's Use Only

Section	Question	Maximum Score	Candidate's Score
A	1–17	30	
B	18–21	20	
C		20	
		20	
	Total Score	90	

Download Notes & More Free Revision Materials at https://teacher.co.ke/notes

© 2020 The Kenya National Examinations Council

910114

Turn over

SECTION A (30 marks)

*Answer **all** the questions in this section in the spaces provided.*

1. State **two** functions of walking area in a zero grazing unit. (1 mark)

.....

.....

2. Give **four** characteristics of succulent roughages. (2 marks)

.....

.....

.....

.....

3. State **four** symptoms of contagious abortion. (2 marks)

.....

.....

.....

.....

4. State **four** factors considered when selecting eggs for marketing. (2 marks)

.....

.....

.....

.....

Download Notes & More Free Revision Materials at https://teacher.co.ke/notes

Teacher.co.ke

5. State **four** maintenance practices that should be carried out on a hoof cutter. (2 marks)

.....

.....

.....

.....

6. State **four** limitations of a tractor as a source of power on the farm. (2 marks)

.....

.....

.....

.....

7. Name **four** beef cattle breeds. (2 marks)

.....

.....

.....

.....

8. State the origin of each of the following dairy cattle breeds: (1 mark)

(a) Friesian .....

(b) Ayrshire .....

9. State **four** control measures for foot rot. (2 marks)

.....

.....

.....

.....

Download Notes & More Free Revision Materials at https://teacher.co.ke/notes

Teacher.co.ke

10. State **four** signs of heat in pigs. (2 marks)

.....

.....

.....

.....

11. State **two** categories of livestock parasites. (1 mark)

.....

.....

12. Name **two** types of calf pens used in cattle production. (1 mark)

.....

.....

13. State **four** ways in which identification in livestock production is important. (2 marks)

.....

.....

.....

.....

14. State **four** preventive measures for livestock diseases. (2 marks)

.....

.....

.....

.....

Download Notes & More Free Revision Materials at https://teacher.co.ke/notes

Teacher.co.ke

15. State **four** reasons for castration in livestock production. (2 marks)

.....

.....

.....

.....

16. Name **four** causes of livestock diseases. (2 marks)

.....

.....

.....

.....

17. State **four** methods of fish preservation. (2 marks)

.....

.....

.....

.....

Download Notes & More Free Revision Materials at https://teacher.co.ke/notes

SECTION B (20 marks)

*Answer **all** the questions in this section in the spaces provided.*

18.

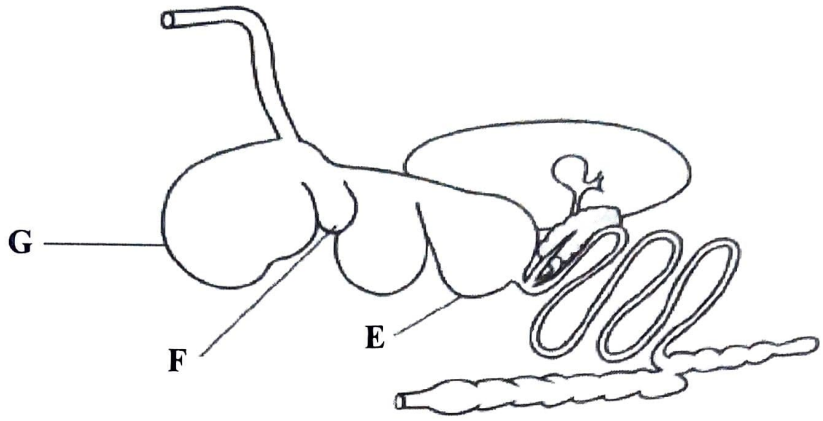

Below is an illustration of the digestive system of livestock.

(a) Name **one** livestock with the digestive system illustrated above. (1 mark)

.....

(b) Name the part labelled:

E ..... (1 mark)

F ..... (1 mark)

(c) State **two** functions of the part labelled part **G.** (2 marks)

.....

.....

.....

Download Notes & More Free Revision Materials at https://teacher.co.ke/notes
Teacher.co.ke

Teacher.co.ke

SECTION B (20 marks)

*Answer **all** the questions in this section in the spaces provided*

18.

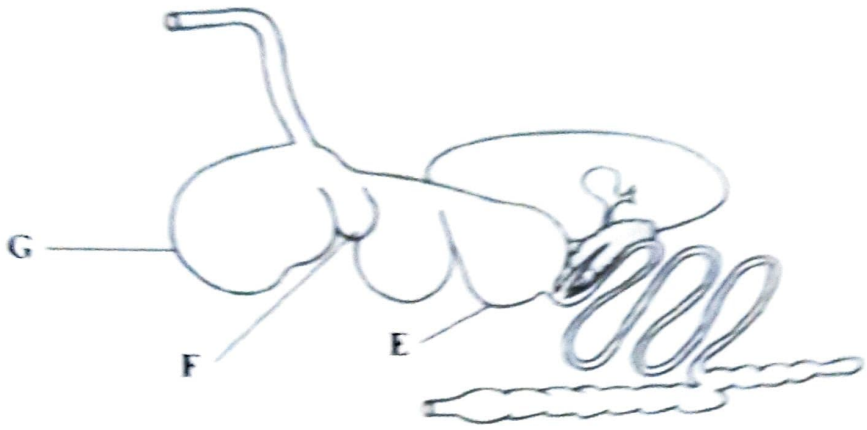

Below is an illustration of the digestive system of livestock.

(a) Name **one** livestock with the digestive system illustrated above. (1 mark)

.....

(b) Name the part labelled:

E ..... (1 mark)

F ..... (1 mark)

(c) State **two** functions of the part labelled part G. (2 marks)

.....

.....

.....

Download Notes & More Revision Materials at Magoli Teachers Notes

19.

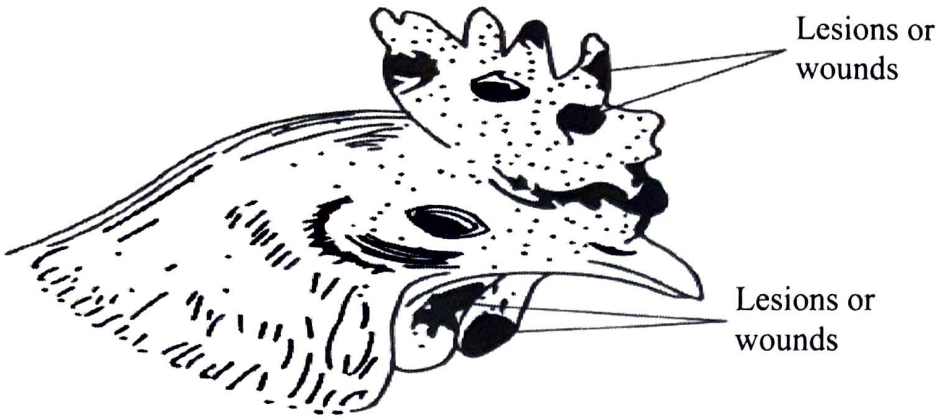

Below is an illustration of a bird infected with a poultry disease.

(a) (i) Identify the disease. (1 mark)

.....

(ii) Name another body part also affected by the lesions or wounds. (1 mark)

.....

(b) State **two** predisposing factors of the disease. (2 marks)

.....

.....

(c) State **one** control measure of the disease. (1 mark)

.....

.....

Download Notes & More Free Revision Materials at https://teacher.co.ke/notes

20.

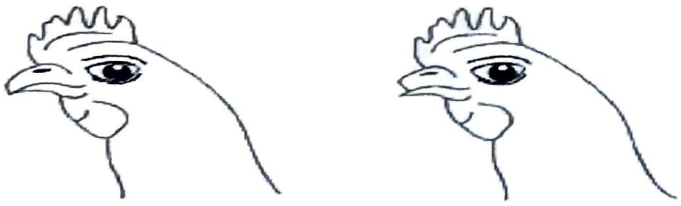

Below is an illustration of a practice carried out in poultry.

Before practice After practice

(a) (i) Identify the practice. (1 mark)

.....

(ii) Give **one** reason why the use of a hot iron is recommended for the practice illustrated. (1 mark)

.....

.....

(b) Name **two** poultry vices controlled by the practice illustrated. (2 marks)

.....

.....

(c) State **one** feeding practice that helps to control these poultry vices. (1 mark)

.....

.....

Teacher.co.ke

Download Notes & More Free Revision Materials at https://teacher.co.ke/notes

21.

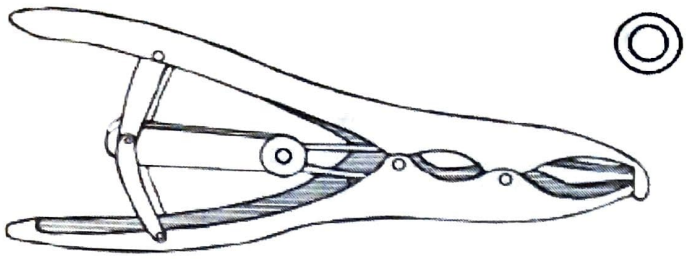

Below is a diagram of a tool used in livestock rearing.

(a) Identify the tool. (1 mark)

.....

(b) State **two** uses of the tool. (2 marks)

.....

.....

(c) Give **two** reasons why farmers prefer using the tool. (2 marks)

.....

.....

Download Notes & More Free Revision Materials at https://teacher.co.ke/notes

SECTION C (40 marks)

*Answer any **two** questions from this section in the spaces provided after **question 24.***

22. (a) Describe **seven** requirements of an ideal calf pen. (7 marks)

(b) State the disadvantages of natural mating in livestock breeding. (8 marks)

(c) Explain **five** predisposing factors of mastitis disease in dairy farming. (5 marks)

23. (a) Explain **nine** qualities of an ideal brooder for day old chicks. (9 marks)

(b) Describe the working mechanism of a four-stroke cycle engine. (11 marks)

24. (a) Explain **five** control measures for tapeworms. (5 marks)

(b) Give the functions of **ten** equipment used in clean milk production. (10 marks)

(c) Describe the life cycle of a one-host tick. (5 marks)

.....

.....

.....

.....

.....

.....

.....

.....

.....

.....

.....

.....

.....

.....

Teacher.co.ke

Download Notes & More Free Revision Materials at https://teacher.co.ke/notes

Teacher.co.ke

Download Notes & More Free Revision Materials at https://teacher.co.ke/notes

Download Notes & More Free Revision Materials at https://teacher.co.ke/notes

Teacher.co.ke

Teacher.co.ke

Download Notes & More Free Revision Materials at https://teacher.co.ke/notes

teacher.co.ke

Download Notes & More Free Revision Materials at https://teacher.co.ke/notes

Teacher.co.ke

Download Notes & More Free Revision Materials at https://teacher.co.ke/notes

THIS IS THE LAST PRINTED PAGE.